# CAT Exam Mock Paper

**Please read the instructions carefully**:

1. This test is based on pattern of previous years' CAT papers.

2. This paper consists of three Sections: Quantitative Ability, Verbal and Reading Comprehension, Data Interpretation & Logical Reasoning.

3. Time allowed for the Exam is 180 minutes

4. Relax. You are competing against yourself.

## SECTION I

## Quantitative Ability

**DIRECTIONS for questions 1 to 7: Answer the questions independently of each other.**

**1. The total cost of 2 pencils, 5 erasers and 7 sharpeners is Rs.30, while 3 pencils and 5 sharpeners cost Rs.15 more than 6 erasers. By what amount (in Rs.) does the cost of 39 erasers and 1 sharpener exceed the cost of 6 pencils?**

(1) 20

(2) 30

(3) It does not exceed

(4) Cannot be determined

collegedunia

**2. If the roots of the equation $(x + 1)(x + 9) + 8 = 0$ are a and b, then the roots of the equation $(x + a)(x + b) - 8 = 0$ are**

(1) 1 and 9

(2) -4 and -6

(3) 4 and 6

(4) Cannot be determined

**3. What is the remainder when 7700 is divided by 100?**

(1) 1

(2) 61

(3) 41

(4) 21

**4. Balram, the local shoe shop owner, sells four types of footwear - Slippers (S), Canvas Shoes (C), Leather Shoes (L) and Joggers (J). The following information is known regarding the cost prices and selling prices of these four types of footwear:**

**(i) L sells for Rs.500 less than J, which costs Rs.300 more than S, which, in turn, sells for Rs.200 more than L.**

**(ii) L costs Rs.300 less than C, which sells for Rs.100 more than S, which, in turn, costs Rs.100 less than C.**

**If it is known that Balram never sells any item at a loss, then which of the following is true regarding the profit percentages earned by Balram on the items L, S, C and J represented by l, s, c and j respectively?**

(1) $l \geq c \geq s \geq j$

(2) $c \geq s \geq l \geq j$

(3) $l \geq s \geq c \geq j$

(4) $s \geq l \geq j \geq c$

**5.**

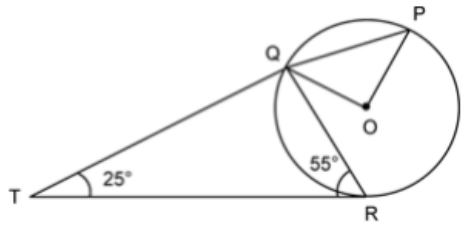

**In the figure below, P, Q and R are points on a circle with centre O. The tangent to the circle at R intersects secant PQ at T. If QRT = 55° and QTR = 25°, find POQ.**

(1) 110°

(2) 100°

(3) 90°

(4) 50°

**6. A sequence of 4 digits, when considered as a number in base 10 is four times the number it represents in base 6. What is the sum of the digits of the sequence?**

(1) 7

(2) 6

(3) 9

(4) 8

**7. Some friends planned to contribute equally to jointly buy a CD player. However, two of them decided to withdraw at the last minute. As a result, each of the others had to shell out one rupee more than what they had planned for. If the price (in Rs.) of the CD player is an integer between 1000 and 1100, find the number of friends who actually contributed?**

(1) 21

(2) 23

(3) 44

(4) 46

**DIRECTIONS for questions 8 and 9: Answer the questions on the basis of the information given below.**

**A robot is designed to move in a peculiar way and it can be set in motion by a microprocessor program. The program can be initiated by assigning a positive rational value to its variable n. The program directs the robot to move in the following way. As soon as the program is started, the robot starts from the point O, moves 2n metres northward and changes its direction by n° to the right. It then moves 2n metres forward and again changes its direction by n° to the right and continues in this manner till it reaches the starting point O, or till it covers a total distance of 1000 m, whichever happens first, and then it stops.**

**8. I assigned a value for n and started the program. If the robot finally came back to O and stopped, what is the total distance that it has covered?**

(1) 180 m

(2) 360 m

(3) 720 m

(4) Cannot be determined

**9. For how many values of n in the intervals [1, 60] does the robot cover less than 1000 m, before it stops?**

(1) 19

(2) 60

(3) 355

(4) Infinite

**DIRECTIONS for questions 10 to 20: Answer the questions independently of each other.**

**10. If N = 888Dup to 100 digits, what is the remainder when N is divided by 625?**

(1) 128

(2) 138

(3) 338

(4) 388

**11. If [log101] + [log102] + [log103] + [log104] + ..... + [log10n] = n, where [x] denotes the greatest integer less than or equal to x, then**

(1) $96 \leq n < 104$

(2) $104 \leq n < 107$

(3) $107 \leq n < 111$

(4) $111 \leq n < 116$

collegedunia.com

**12.**

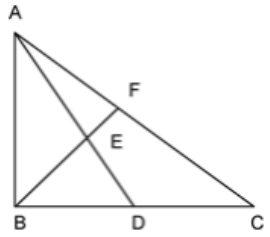

**In the figure below, BD = 8 cm and DC = 6 cm. AE : ED = 3 : 4. If AF = 12 cm, find AC (in cm).**

(1) 28

(2) 38

(3) 44

(4) 40

**13. A regular polygon has an even number of sides. If the product of the length of its side and the distance between two opposite sides is 1/4th of its area, find the number of sides it has.**

(1) 6

(2) 8

(3) 20

(4) 16

**14. There are three cities A, B and C, not on the same straight road. Two buses P and Q start simultaneously from A and B respectively towards C. By the time Q reaches C, P is exactly halfway to C. Immediately after Q reaches C, it starts travelling towards A and it crosses P at a point 165 km from A. The ratio of the speeds of P and Q is 3 : 5. Assume that the roads joining A to C, B to C and B to A are all straight roads. If B is twice as far as from A as it is from C and P would take to cover the distance from A to B, how much time would Q take to cover the distance from C to A?**

(1) 2 2/5 Hours

(2) 3 hours

(3) 3 3/5 Hours

(4) 4 hours

collegedunia.com

**15. Two positive real numbers, a and b, are expressed as the sum of m positive real numbers and n positive real numbers respectively as follows:**

**a = s1 + s2 + ...+ s m and**

**b = t1 + t2 + ...+ tn**

**If [a] = [s1] + [s2] + ... + [sm] + 4 and [b] = [t1] + [t2] + ... + [tn] + 3, where [x] denotes the greatest integer less than or equal to x, what is the minimum possible value of m + n?**

(1) 6

(2) 10

(3) 8

(4) 9

**16. Consider two figures A and D that are defined in the co-ordinate plane. Each figure represents the graph of a certain function, as defined below :**

**A: | x | - | y | = a**

**D: | y | = d**

**If the area enclosed by A and D is 0, which of the following is a possible value of (a, d)?**

(1) (2, 1)

(2) (-2, 1)

(3) (-2, 3)

(4) (2, 3)

**17. A natural number n is such that 120 n ≤ 240. If HCF of n and 240 is 1, how many values of n are possible?**

(1) 24

(2) 32

(3) 36

(4) 40

18. If $S = \frac{2}{10} + \frac{6}{10^2} + \frac{12}{10^3} + \frac{20}{10^4} + \frac{30}{10^5} + \frac{42}{10^6} + \ldots\ldots\ldots$ **find the value of S?**

(1) 24/90

(2) 242/900

(3) 245/900

(4) 200/729

**19. If the sum to infinity of the series 2 + (2 - d) 2/3 + (2 + d) 4/9 + (2 + 3d) 8/27 +... is 5/2, what is the value of d?**

(1) 7/12

(2) -7/12

(3) -5/12

collegedunia.com

(4) 5/12

**20. The first n natural numbers, 1 to n, have to be arranged in a row from left to right. The n numbers are arranged such that there are an odd number of numbers between any two even numbers as well as between any two odd numbers. If the number of ways in which this can be done is 72, then find the value of n.**

(1) 6

(2) 7

(3) 8

(4) More than 8

**21. The price of Darjeeling tea (in rupees per kilogram) is 100 + 0.10n on the nth day of 2007 (n = 1, 2, ..., 100), and then remains constant. On the other hand, the price of Ooty tea (in rupees per kilogram) is 89 + 0.15n on the nth day of 2007 (n = 1, 2, ..., 365). On which date in 2007 will the prices of these two varieties of tea be equal?**

1) May 21

2) April 11

3) May 20

4) April 10

5) June 30

collegedunia.com

**22. A train running at the speed of 60 km/hr crosses a pole in 9 seconds. What is the length of the train?**

1). 120 metres

2). 180 metres

3). 324 metres

4). 150 metres

**23. A, B and C can do a piece of work in 20, 30 and 60 days respectively. In how many days can A do the work if he is assisted by B and C on every third day?**

1). 12 days

2). 15 days

3). 16 days

4). 18 days

**24. The cost price of 20 articles is the same as the selling price of x articles. If the profit is 25%, then the value of x is:**

1). 15

2). 16

3). 18

4). 25

**25. A father said to his son, "I was as old as you are at the present at the time of your birth". If the father's age is 38 years now, the son's age five years back was:**

1). 14 years

2). 19 years

3). 33 years

4). 38 years

**26. The greatest number of four digits which is divisible by 15, 25, 40 and 75 is:**

1). 9000

2). 9400

3). 9600

4). 9800

**27. Running at the same constant rate, 6 identical machines can produce a total of 270 bottles per minute. At this rate, how many bottles could 10 such machines produce in 4 minutes?**

1). 648

2). 1800

3). 2700

collegedunia

4). 10800

**28. A can contains a mixture of two liquids A and B is the ratio 7:5. When 9 litres of mixture are drawn off and the can is filled with B, the ratio of A and B becomes 7:9. How many litres of liquid A was contained by the can initially?**

1). 10

2). 20

3). 21

4). 25

**29. Mr. Thomas invested an amount of Rs. 13,900 divided in two different schemes A and B at the simple interest rate of 14% p.a. and 11% p.a. respectively. If the total amount of simple interest earned in 2 years be Rs. 3508, what was the amount invested in Scheme B?**

1). Rs. 6400

2). Rs. 6500

3). Rs. 7200

4). Rs. 7500

5). None of these

collegedunia

**30. A rectangular park 60 m long and 40 m wide has two concrete crossroads running in the middle of the park and rest of the park has been used as a lawn. If the area of the lawn is 2109 sq. m, then what is the width of the road?**

1). 2.91 m

2). 3 m

3). 5.82 m

4). None of these

**31. A tank is filled by three pipes with uniform flow. The first two pipes operating simultaneously fill the tank in the same time during which the tank is filled by the third pipe alone. The second pipe fills the tank 5 hours faster than the first pipe and 4 hours slower than the third pipe. The time required by the first pipe is:**

1). 6 hours

2). 10 hours

3). 15 hours

4). 30 hours

**32. Which of the following statements is not correct?**

1). $\log_{10} 10 = 1$

2). $\log (2 + 3) = \log (2 \times 3)$

3). $\log_{10} 1 = 0$

4). $\log (1 + 2 + 3) = \log 1 + \log 2 + \log 3$

**33. From a point P on a level ground, the angle of elevation of the top tower is 30º. If the tower is 100 m high, the distance of point P from the foot of the tower is:**

1). 149 m

2). 156 m

3). 173 m

4). 200 m

**34. Two students appeared at an examination. One of them secured 9 marks more than the other and his marks was 56% of the sum of their marks. The marks obtained by them are:**

1). 39, 30

2). 41, 32

3). 42, 33

4). 43, 34

collegedunia

## SECTION II

## Verbal Ability

**DIRECTIONS for question 35: The following question has a set of five sequentially ordered statements. Each statement can be classified as one of the following.**

**- Facts, which deal with pieces of information that one has heard, seen or read, and which are open to discovery or verification (the answer option indicates such a statement with an 'F').**

**- Inferences, which are conclusions drawn about the unknown, on the basis of the known (the answer option indicates such a statement with an 'I').**

**- Judgements, which are opinions that imply approval or disapproval of persons, objects, situations and occurrences in the past, the present or the future (the answer option indicates such a statement with a 'J').**

**Select the answer option that best describes the set of statements.**

**35. (A) The renewed corporate interest in power is welcome, given the huge investment backlog in the vexed sector and the routine revenue leakages.**

**(B) Reportedly, industrial houses like Reliance Industries and the Aditya Birla Group are keen to foray into power equipment manufacture.**

**(C) In tandem, we need proactive policy to wipe out continuing losses of state power utilities, and regular disclosure of SEB finances.**

**(D) Of late, the tendency has been to clamp up on the huge annual losses of power utilities - the latest Economic Survey like the previous one is mum on losses, subsidies and plain theft of power; instead we have some pious intentions to gather 'baseline data' and use information technology application for accounting and auditing power distribution.**

**(E) We do need to step up IT for meter reading, billing and collections, of course, but in parallel, what is essential indeed vital, is improved governance in power delivery and follow through.**

(1) JFIFJ

(2) IJFJJ

(3) FJJIF

(4) JFJIJ

**DIRECTIONS for questions 36 and 37: In each question, four different ways of presenting an idea are given. Choose the one that conforms most closely to Standard English usage.**

**36. (A) The inflexibility of the laws, which prevent them from being adapted for emergencies, may in certain cases render them pernicious and thereby cause the ruin of the state in a time of crisis.**

**(B) The inflexibility of the laws, which prevents them from being adapted for emergencies may in certain cases render them pernicious, thereby causes the ruin of the state in a time of crisis.**

**(C) The inflexibility of the laws, which prevents them from being adapted to emergencies, may in certain cases render them pernicious, and thereby cause the ruin of the state in a time of crisis.**

**(D) The inflexibility of the laws, which prevents them from being adapted for emergencies may in certain cases render them pernicious, and thereby causing the ruin of the state in a time of crisis.**

(1) A

(2) B

(3) C

(4) D

collegedunia.com

**37. (A) Human talents vary considerably, within a fixed framework that is characteristic of the species, and that permits ample scope for creative work, including the creative work of appreciating the achievements of others.**

**(B) Human talents vary considerably within a fixed framework that is characteristic to the species, and which permits ample scope for creative work, including the creative work of appreciating the achievements of others.**

**(C) Human talents vary considerably, within a fixed framework that is characteristic for the species, and that permits ample scope for creative work, including the creative work of appreciating achievements of others.**

**(D) Human talents vary considerably, within a fixed framework that is characteristic of the species, and which permits ample scope for creative work, including the creative work of appreciating achievements of others.**

(1) A

(2) B

(3) C

(4) D

**DIRECTIONS for question 38: In the following question, there are five sentences/paragraphs. The sentence/ paragraph labelled A is in its correct place. The four that follow are labelled B, C, D and E, and need to be arranged in the logical order to form a coherent paragraph/ passage. From the given options, choose the most appropriate option.**

**38. (A) The driving force of the 'nuclear renaissance' is a claim that nuclear power, once up and running, is a carbon-free energy source. The assertion is that a functioning nuclear reactor creates no greenhouse gases and thus contributes nothing to global warming or chaotic weather.**

**(B) The frequently repeated notion that nuclear power is a carbonfree energy source is simply untrue.**

**(C) At every stage of the cycle greenhouse gases are released into the atmosphere from burning diesel, manufacturing steel and cement and, in the circumpolar regions of the planet, by disturbance of the tundra which releases large amounts of methane, a particularly potent greenhouse gas.**

**(D) That part is almost true, but the claim ignores the total environmental impact of nuclear energy, which includes a long and complicated chain of events known in the industry as the 'nuclear cycle' which begins with finding, mining, milling and enriching uranium, then spans through plant construction and power generation to the reprocessing and eventual storage of nuclear waste, all of which creates tons of CO2.**

**(E) Even the claim that a functioning nuclear power facility is co2-free is challenged by the fact that operating plant requires an external power source to run, and that electricity is almost certain to come from a fossil-fuelled plant.**

(1) DCEB

(2) EBCD

(3) DEBC

(4) EDCB

**DIRECTIONS for questions 39 and 40: Each of the following questions has a paragraph from which the last sentence has been deleted. From the given options, choose the one that completes the paragraph in the most appropriate way.**

**39. Jawaharlal Nehru seemed an unlikely candidate to lead India towards its vision. Under the cotton Khadi he wore in deference to the dictates of Congress, he remained the quintessential English gentleman. In a land of mysteries, he was a cool rationalist. The mind that had exulted in the discovery of science at Cambridge never ceased to be appalled by his fellow Indians who refused to stir from their homes on days proclaimed inauspicious by their favourite astrologers. He was a publicly declared agnostic in the most intensely spiritual area**

**in the world, and he never ceased to proclaim the horror the word 'religion' inspired in him. Nehru despised India's priests, her sadhus, her chanting monks and pious 'skerkhs'.**

(1) And yet, the India of those sadhus and the superstition-haunted masses had accepted Nehru.

(2) They had only served, he felt, to impede her progress.

(3) The Mahatma had made it clear that it was on his shoulders that he wished his mantle to fall.

(4) Nehru's heart told him to follow the Mahatma and his heart, he would later admit, had been right.

**40. Birth rates have fallen dramatically - and voluntarily. Coercive birth control, including paying people not to have babies, was discredited and abandoned decades ago. Nearly two-thirds of the couples in poor countries now use birth control, and not because some patriarchal westerner told them to. In the 1970s, the government of Bangladesh offered people in the Matlals region low cost contraceptive supplies and advice. Birth rates promptly fell well below those of neighbouring regions. So Bangladesh extended the service nationally and its birth rate plummeted from six children per woman to three.**

(1) The 'population bomb' has already gone off.

(2) Given the choice, people want fewer children.

(3) Governments want fewer children since their own life expectancy falls with rising numbers.

(4) Even when birth rates fall, there is a lag which means population keeps growing far decades until birth and death rates even out.

**DIRECTIONS for questions 41 and 42: In each question, there are five sentences. Each sentence has pairs of words/phrases that are italicized and highlighted. From the italicized and highlighted word(s)/phrase(s), select the most appropriate word(s)/phrase(s) to form correct sentences. Then, from the options given, choose the best one.**

**Q.41. (i) The municipal *councillor* (A) / *counsellor* (B) promised to improve civic amenities in the suburbs.**

**(ii) Jean's *adopted* (A) / *adoptive* (B) patents dote on her and cater to her every whim.**

**(iii) The *venal* (A) / *venial* (B) official was caught red - handed accepting bribe.**

**(iv) We have now shifted our residence farther (A) / further (B) away from the main city.**
**(v) She claims to be of aristocratic *dissent* (A) / *descent* (B).**

(1) AAABB

(2) BBABB

(3) ABBAB

(4) ABAAB

collegedunia.com

**42. (i) While evacuating people from the flood ravaged areas *precedence* (A) / *precedent* (B) was given to women and children.**

**(ii) The best way to reach the summit is by trekking up the hill, *alternately* (A) / *alternatively* (B) you can go on horse-back**

**iii) His impeccable manners perfectly *complimented* (A) / *complemented* (B) his polished looks and fashionable attire.**

**(iv) There has been a *noticeable* (A) / *notable* (B) improvement in Tarun's academic performance lately.**

**(v) You must be *discreet* (A) / *discrete* (B) about your plans**

(1) AABAB

(2) ABBBB

(3) BABAA

(4) ABBAA

**DIRECTIONS for questions 43 and 44: In each of the following questions, the word at the top is used in four different ways, numbered 1 to 4. Choose the option in which the usage of the word is INCORRECT or INAPPROPRIATE.**

**43. PULL**

(1) Pull aside the curtains and let in some fresh air.

(2) I decided to pull away from the venture due to differences of opinion with my partners.

(3) Being a charismatic leader that he is, he can certainly pull the crowds.

(4) The municipal corporation has decided to pull down all illegal constructions in the city.

**44. SHADE**

(1) Nina's bedroom was painted in a soft shade of pink.

(2) Abdul is a dubious character who is suspected of being involved in several shady deals. (3) The weary traveler rested for a while in the shade of a tree.

(4) The people in the strife torn region have been living in the shade of fear for several years.

**DIRECTIONS for questions 45 to 48: Read the following passage and answer the questions that follow it.**

**Organic food is a two-billion pound industry grown fat on the back of celebrity endorsement and a well-heeled middle class seduced by claims that it is good for health. Prince Charles is one of its most enthusiastic and pro-active promoters. Not content with simply consuming it, he has his own lucrative line in overpriced organic products including biscuits which taste more like chalk.**

**But now questions are being raised about some of the basic assumptions that have contributed to the popularity of organic food and the phenomenal growth of this sector in the past decade. People are asking: is organic food really worth the price which is often three times more than that of normal food?**

**This follows new research by a group of British scientists who found that organic food offered no extra benefit over the ordinary cheaper foodstuff. In a controversial report, experts from the London School of Hygiene and Tropical Medicine say there is no evidence that organic food is more nutritional or healthier than food produced using fertilizers. For example, the expensive free-range chicken (sold as a "premium" product) has the same nutritional value as the factory-farmed chicken; and similarly, there is no difference between organic and non-organic vegetables or dairy produce.**

**The research, based on data published over the past 50 years and said to be the most comprehensive review ever of the relative benefits of organic food, strikes at the very heart of what has been portrayed by campaigners as its USP - that it is healthier than conventional food and therefore worth paying a "bit "extra.**

**Dr. Alan Dangour, who led the study, was unambiguous in rejecting claims made for organic food. "Looking at all of the studies published in the last 50 years, we have concluded that there's no good evidence that consumption of organic food is beneficial to health based on the nutrient content," he said.**

**The report, commissioned by the government's Food Standards Agency and published in the American Journal of Clinical Nutrition, concluded that "organically and conventionally produced crops and livestock products are broadly comparable in their nutrient content." A "small number of differences" were noted but these were "unlikely to be of any public health relevance."**

**In a pointed reference to the hype over the supposed benefits of organic food, the FSA said the research was aimed at helping people make "informed choices" about what they ate. In other words, it was concerned that the high-profile campaign for organic food, dressed up as an ethical issue, was preventing people from making "informed choices" and they were being sold things on false premises.**

**"Ensuring people have accurate information is absolutely essential in allowing us all to more informed choices about the food we eat. This study does not mean that people should not eat organic food. What it shows is that there is little, if any, nutritional difference between organic and conventionally produced food and that there is no evidence of additional health**

**benefits from eating organic food," said Gill Fine, FSA's Director of Consumer Choice and Dietary Health.**

**In the organic food circles, the report has caused fury with campaigners alleging that it is all part of a "cancerous conspiracy" to defame the organic food movement. Newspapers have been full of angry letters denouncing the report as "selective," "misleading" and "limited."**

**The Soil Association, which campaigns for "planet-friendly organic food and farming," is furious that the research crucially ignored the presence of higher pesticide residues in conventional food. Some have defended organic food arguing that it is not about health alone but also involves wider environmental and social issues.**

**However, even those who agree that the report may be "flawed" in some respects believe that it is an important contribution to the debate on organic food.**

**"Yet the report - for all its alleged flaws - is an important one. For a start, it is certainly not the work of dogmatic and intractably hostile opponents of the cause… In fact, it raises key global issues… After all, if organic food is no more beneficial in terms of nutrition than other, standard foodstuffs, why should we pay excessive price to eat the stuff? Why devote more land to its production," asked Robin McKie, Science Editor of The Observer.**

**There is also a view that the fad for organic food is a bit of a class thing - something to do with the idea that if something is expensive it is also good. So, a Marks & Spencer cheese sandwich is supposed to taste better than a similar sandwich at Subway next door; everything at Harrods is out of this world; and similarly you don't know what you are missing if organic food is not your preferred choice. There is said to be a whiff of snobbery about buying into an expensive lifestyle choice. Will science bring them down to earth?**

**45. All of the following are the author's views on organic food EXCEPT**

(1) It is insipid

(2) It is very costly

(3) It is not more nutritious than conventional food

(4) It is patronized by the rich.

**46. Which of the following factors/aspects, related to organic food, has the result of the FSA study primarily called into question?**

(1) The nutritional value

(2) The health benefits

(3) The celebrity endorsement

(4) The presence of pesticides

**47. According to the passage, defenders of organic food are of the opinion that the FSA study**

(1) is not representative and scientific.

(2) has been promoted by those who have vested interest in conventional food.

(3) is flawed and has been projected as an ethical issue.

(4) is not balanced and has not taken a comprehensive view of the issue.

**48. In this passage, the author essentially**

(1) analyses the pros and cons of promoting organic food.

(2) debunks the findings of a study on organic food.

(3) reports the findings of a research on organic food and checks the veracity of its claim.

(4) discusses the debate which has followed the findings of a study on organic food.

**DIRECTIONS for questions 49 to 51: Read the following passage and answer the questions that follow it.**

**Some artists go out in a blaze of glory. Pierre-Auguste Renior went out in a blaze of kitsch. At least, that's the received opinion about the work of his final decades: all those pillowy nudes, sunning their abundant selves in dappled glades; all those peachy girls, strumming guitars and idling in bourgeois parlors; all that pink. In the long twilight of his career, the old man found his way to a kissable classicism that modern eyes can find awfully hard to take.**

**All the same, the Renoir of this period - the three very productive decades before his death in 1919 at the age of 78 - fascinated some of the chief figures of modernism. Picasso was on board; his thick - limbed 'neoclassical' women from the 1920 are indebted to Renior. So was Matisse, who had one eye on Renoir's Orientalist dress-up fantasies like the Concert, with its flattened space and overall patterning, when he produced his odalisques. Given that so much of late Renior seems saccharine and semi comical to us, is it still possible to see what made it modern to them?**

**Yes and no. To understand the Renoir in the 20th Century you have to remember that before he became a semiclassicist, he was a consummate Impressionist. You need to picture him in 1874, 33 years old, painting side by side with Monet in Argenteuil, teasing out the new possibilities of sketchy brushwork to capture fleeting light as it fell across people and things in an indisputably modern world.**

**But in the decade that followed, Renoir became one of the movement's first apostates. Impressionism affected many people in the 19th century in much the way the internet does now. It both charmed and unnerved them. It brought to painting a novel immediacy, but it also gave back a world that felt weightless and unstable. What we now call post -**

**Impressionism was the inevitable by-product of that anxiety. Artists like Seurat and Gauguin searched for an art that owed nothing to the stale models of academicism but possessed the substance and authority that Impressionism had let fall away.**

**For Renoir, a turning point came during his honeymoon to Rome and Naples in 1881. Face to face with the firm outlines of Raphael and the musculature of Michelangelo, he lost faith in his flickering sunbeams. He returned to France determined to find his way to lucid, distinct forms in an art that reached for the eternal, not the momentary. By the later years of that decade, Renoir had lost his taste for the modern world anyway. As for modern women, in 1888 he could write, "I consider that women who are authors, lawyers and politicians are monsters". ("The woman who is an artist," he added graciously, "is merely ridiculous.")**

**Ah, but the woman who is a goddess - or at least harks back to one - that's different matter. It would be Renoir's aim to reconfigure the female nude in a way that would convey the spirit of the classical world without classical trappings. Set in "timeless" outdoor settings, these women by their weight and scale and serenity alone - along with their often recognizably classical poses - would point back to antiquity.**

**For a time, Renior worked with figures so strongly outlined that they could have been put down by Ingres with a jackhammer. By 1892, he had drifted back toward a fluctuating impressionist brushstroke. Firmly contoured or flickering, his softly scalped women are as fullbodied as Doric columns. This was one of the qualities that caught Picasso's eye, especially after his first trip to Italy, in 1917. He would assimilate Renoir along-side his own sources in Iberian sculpture and elsewhere to come up with a frankly more powerful, even haunting, amalgam of the antique and the modern in paintings like Woman in a White Hat.**

**Renior was most valuable as a stepping - stone for artists making more potent use of the ideas he was developing. The heart of the problem is the challenge. Renoir set for himself: to reconcile classical and Renaissance models with the 18th century French painters he loved. To synthesize the force and clarity of classicism with the intimacy and charm of the Rococo is a nearly impossible trick. How do you cross the power of Phidias with the delicacy of Fragonard? The answer: at your own risk - especially the risk of admitting into your work the weaknesses of the Rococo. It's fine line between charming and insipid, and 18th century French painters crossed it all the time. So did Renoir.**

**49. All of the following are true in light of the passage EXCEPT.**

(1) Fragonard is an 18th century artist.

(2) Picasso combined classicism and modernism in 'Woman in a white Hat".

(3) Renoir was a semi - Classicist, who became an Impressionist.

(4) Gauguin suffered from post - Impressionism anxiety.

**50. We can infer from the passage that the word 'odalisques' means**

(1) pillars

(2) landscapes

(3) figures

(4) women

**51. The passage suggests that**

(1) Renoir was greatly misunderstood in his lifetime.

(2) Classicism and modernism don't go together.

(3) Renoir's later work appealed to modern tastes.

(4) Renoir's artistic appeal waned in the twilight of his career.

**DIRECTIONS for questions 52 to 54: Read the following passage and answer the questions that follow it.**

**Humans have a basic need to perceive themselves as part of a grand scheme, of a natural order that has a deeper significance and greater endurance than the petty affairs of daily life. The incongruous mismatch between the futility of the human condition and the brooding majesty of the cosmos compels people to seek a transcendent meaning to underpin their fragile existence.**

**For thousands of years this broader context was provided by tribal mythology and storytelling. The transporting qualities of those narratives gave human beings a crucial spiritual anchor. All cultures lay claim to haunting myths of other-worldliness: from the dreaming of the Australian Aborigines or the Chronicles of Narnia, from the Nirvana of Buddhism to the Christian Kingdom of Heaven. Over time, the humble campfire stories morphed into the splendour and ritual of organized religion and the great works of drama and literature.**

**Even in our secular age, where many societies have evolved to a post-religious phase, people still have unfulfilled spiritual yearnings. A project with the scope and profundity of SETI (search for extraterrestrial intelligence) cannot be divorced from this wider cultural context, for it too offers us the compelling promise that this could happen any day soon. As writer David Brin has pointed out, 'contact with advanced alien civilizations may carry much the same transcendental or hopeful significance as any more traditional notion of "salvation from above". I have argued that if we did make contact with an advanced extraterrestrial community, the entities with which we would be dealing would approach godlike status in our eyes. Certainly they would be more godlike than humanlike; indeed, their powers would be greater than those attributed to most gods in human history.'**

**So is SETI itself in danger of becoming a latter day religion? Science fiction writer Michael Crichton thought so. He said: "Faith is defined as the firm belief in something for which**

**there is no proof," he explained. "The belief that there are other life forms in the universe is a matter of faith. There is not a single shred of evidence for any other life forms, and in forty years of searching, none has been discovered." Writer Margaret Wertheim has studied how the concept of space and its inhabitants has evolved over several centuries. She traces the modern notion of aliens to Renaissance writers such as the Roman Catholic Cardinal Nichols of Cusa, who considered the status of man in the universe in relation to celestial beings such as angels.**

**With the arrival of the scientific age, speculations about alien beings passed from theologians to science fiction writers, but the spiritual dimension remained just below the surface. Occasionally it is made explicit, as in Olaf Stapledon's Star Maker, David Lindsay's A Voyage to Arcturus, or Steven Spielberg's Close Encounters of the Third Kind, which is strongly reminiscent of John Bunyan's A Pilgrim's Progress. These are iconic images that resonate deeply with the human psyche, and shadow the scientific quest to discover intelligent life beyond Earth…**

**52. It can be inferred from the passage that, 'Close Encounters of the Third Kind'**

(1) is a modern, scientific version of John Bunyan's Pilgrim's Progress.

(2) explores the spiritual unknown in the scientific quest to discover the extraterrestrial.

(3) is the work of a theologian-turned science fictionist.

(4) speculates on intelligent life in outer space and reflects vivid spiritual overtones.

**53. Which of the following statements reflects or captures the author's view on the search for extraterrestrial intelligence?**

(1) It is a vain attempt by man to underpin his fragile existence.

(2) It is in danger of becoming a latter day religion.

(3) Were the search to yield positive results, man would accord those creatures super god status.

(4) The belief that there are aliens in the universe springs from enormous faith and the pursuit reflects man's spiritual urge.

**54. Great literary works, according to the passage**

(1) had their origins in the spiritual age.

(2) evolved from tribal tales.

(3) were a product of the Renaissance.

(4) dwelt on the spiritual.

collegedunia.com

**DIRECTIONS for Questions 55 to 58: For the word given at the top of each table, match the dictionary definitions on the left (A, B, C, D) with their corresponding usage on the right (E, F, G, H). Out of the four possibilities given in the boxes below the table, select the one that has all the definitions and their usages correctly matched.**

**Q.55**

| Exceed | |
|---|---|
| Dictionary Definition<br>A. To extend outside of, or enlarge beyond; used chiefly in strictly physical relations | Usage<br>E. The mercy of god exceeds our finite minds. |
| B. To be greater than or superior to | F. Their accomplishments exceed our expectations. |
| C. Be beyond the comprehension of | G. He exceed his authority when he paid his brother's gambling debts with money from the trust. |
| D. To go beyond a limit set by (as an authority or privilege) | H. If this rain keeps up, the river will exceed its banks by morning. |

1. A H
   B F
   C E
   D G

2. A H
   B E
   C F
   D G

3. A G
   B F
   C E
   D H

4. A F
   B G
   C H
   D E

**Q.56**

| Infer | |
|---|---|
| Dictionary Definition<br>A. To derive by reasoning or | Usage<br>E. We see smoke and infer fire. |

collegedunia

| Implication | |
|---|---|
| B. To surmise | F. Given some utterance, a listener may infer from it things which the utterer never implied. |
| C. To point out | G. I waited all day to meet him, from this you can infer my zeal to see him. |
| D. To hint | H. She did not take part in the debate except to ask a question inferring that she was not interested in the debate. |

1) A G
   B H
   C E
   D F

2) A F
   B H
   C E
   D G

3) A H
   B G
   C F
   D E

4) A E
   B F
   C G
   D H

**Q. 57**

| Relief | |
|---|---|
| Dictionary Definition<br>A. Removal or lightening of something distressing. | Usage<br>E. A ceremony follows the relief of a sentry after the morning shift. |
| B. Aid in the form of necessities for the indigent | F. It was a relief to take off the tight shoes. |
| C. Diversion | G. The only relief I get is by playing cards |
| D. Release from the performance of duty | H. Disaster relief was offered to the victims. |

collegedunia.com

1) A F
B H
C E
D G

2) A F
B H
C G
D E

3) A H
B F
C G
D E

4) A G
B E
C H
D F

collegedunia.com

**Q.58**

| Purge | |
|---|---|
| Dictionary Definition<br>A. Remove a stigma from the name of | Usage<br>E. The opposition was purged after the coup. |
| B. Make clean by removing whatever is superfluous, foreign | F. The committee heard his attempt to purge himself of a charge of heresy. |
| C. Get rid of | G. Dru gs that purge the bowels are often bad for the brain. |
| D. To cause evacuation of | H. It is recommended to purge water by distillation |

1) A E
B G
C F
D H

2) A F
B E
C H
D G

3) A H
B F
C G
D E

4) A F
B G
C H
D E

**DIRECTIONS for Question 59 to 63: In each of the following sentences, parts of the sentence are left blank. Beneath each sentence, four different ways of completing the sentence are indicated. Choose the best alternative from among the four.**

**Q.59. But _____ are now regularly written to describe well-established practices, organisations and institutions, not all of which seem to be _____ away.**

1) reports, withering
2) stories, trading
3) books, dying
4) obituaries, fading

**Q.60. The Darwin who _____ is most remarkable for the way in which he _____the attributes of the world class thinker and head of the household.**

1) comes, figures
2) arises, adds
3) emerges, combines
4) appeared, combines

**Q. 61. Since her face was free of _____ there was no way to _____ if she appreciated what had happened.**

1) make-up, realise
2) expression, ascertain
3) emotion, diagnose

4) scars, understand

**Q. 62. In this context, the _____ of the British labour movement is particularly _____ .**

1) affair, weird
2) activity, moving
3) experience, significant
4) atmosphere, gloomy

**Q. 63. Indian intellectuals may boast, if they are so inclined, of being _____ to the most elitist among the intellectual _____ of the world.**

1) subordinate, traditions
2) heirs, cliques
3) ancestors, societies
4) heir, traditions

collegedunia.com

**DIRECTIONS for Questions 64 to 66: Choose the grammatically correct sentence from among the four options given.**

**Q. 64.**

1) I am not one of those who believe everything they hear.
2) I am not one of these who believes everything I hear.
3) I am not one of those who believes everything he hears.
4) I am not one of those who believes in everything one hears.

**Q. 65.**

1) There's Mr. Som, whom they say is the best singer in the country.
2) There's Mr. Som, who they say is the best singer in the country.
3) There is Mr. Som, whom they say is the best singer in the country.
4) There is Mr. Som who, they say is the best singer in the country.

**Q. 66.**

1) Today we love, what tomorrow we hate; today we seek, what tomorrow we shun, today we desire, what tomorrow we fear.

2) Today, we love what tomorrow we hate, today, we seek what tomorrow we shun, today, we desire what tomorrow we fear.
3) Today we love what tomorrow we hate, today we seek what tomorrow we shun, today we desire what tomorrow we fear.
4) Today we love what tomorrow we hate; today we seek what tomorrow we shun; today we desire what tomorrow we fear.

## Section III

## Data Interpretation and Logical Reasoning

**DIRECTIONS for questions 67 to 70: Answer the questions on the basis of the information given below.**

**Mr Suzuki, a car dealer, sold cars of only two brands, A and B, in the previous year. This year, he introduced a new brand, C. The number of cars of brand A and brand B sold in the previous year were in the ratio 3 : 2, and the ratio of the number of cars sold in the previous year to that sold in this year is 2 : 3 for brand A and 2 : 5 for brand B. Further, the number of cars of brand C sold this year forms 81% of the total number of cars sold this year.**

**Q67. Find the number of cars of brand C sold this year, given that a total of 24 cars of brand A were sold in the previous year.**

(1) 324

(2) 648

(3) 162

(4) 243

collegedunia

**Q68. What is the percentage increase in the total number of cars sold this year when compared to the total number of cars sold in the previous year?**

(1) 400%

(2) 600%

(3) 900%

(4) 1000%

**Q69. In the next year, Mr.Suzuki wants to increase the total sales by 80%, compared to the total sales this year, by keeping the sales of each of A, B and C at the same level as that in this year and introducing a new brand D. By what percent will the number of cars of brand D (to be sold next year) be more than the total number of cars sold last year?**

(1) 400%

(2) 600%

(3) 900%

(4) 700%

**Q70. If a total of 380 cars were sold this year, and the sales of C this year were nil, instead of 81% of total sales, then how many cars of brand A were sold in the previous year?**

(1) 140

(2) 120

(3) 100

(4) 160

**DIRECTIONS for Questions 71 to 75: Answer the questions based on the following information: The amount of money invested (in rupees crore) in the core infrastructure areas of two districts, Chittoor and Khammam, Andhra Pradesh as follows:**

| **Factors** | **Chittoor District** | | **Khammam District** | |
|---|---|---|---|---|
| | **1995** | **1996** | **1995** | **1996** |
| Electricity | 815.2 | 1054.2 | 2065.8 | 2365.1 |
| Chemical | 389.5 | 476.7 | 745.5 | 986.4 |
| Thermal | 690.4 | 565.9 | 1232.7 | 1026.3 |
| Solar | 468.1 | 589.6 | 1363.5 | 1792.1 |
| Nuclear | 617.9 | 803.1 | 1674.3 | 2182.1 |
| **Total** | **2981.1** | **3489.5** | **7081.6** | **8352.0** |

**Q71. By what percent was the total investment in the two districts more in 1996 as compared to that in 1995?**

1. 14%
2. 21%
3. 24%
4. 18%

**Q72. Approximately how many times the total investment in Chittoor was the total investment in Khammam?**

1. 2.8
2. 2.0
3. 2.4
4. 1.7

**Q73. The investment in Electricity and Thermal Energy in 1995 in these two districts formed what percent of the total investment made in that year?**

1. 41%
2. 47%
3. 52%
4. 55%

**Q74. In Khammam district the investment in which area in 1996 showed the least percent increase over the investment in that area in 1995?**

1. Electricity
2. Chemical
3. Solar
4. Nuclear

**Q75. If the total investment in Khammam shows the same rate of increase in 1997, as it had shown from 1995 to 1996, what appropriately would be the total investment in Khammam in 1997 (in Rs. crore)?**

1. 9,850
2. 10,000
3. 9,170
4. 8,540

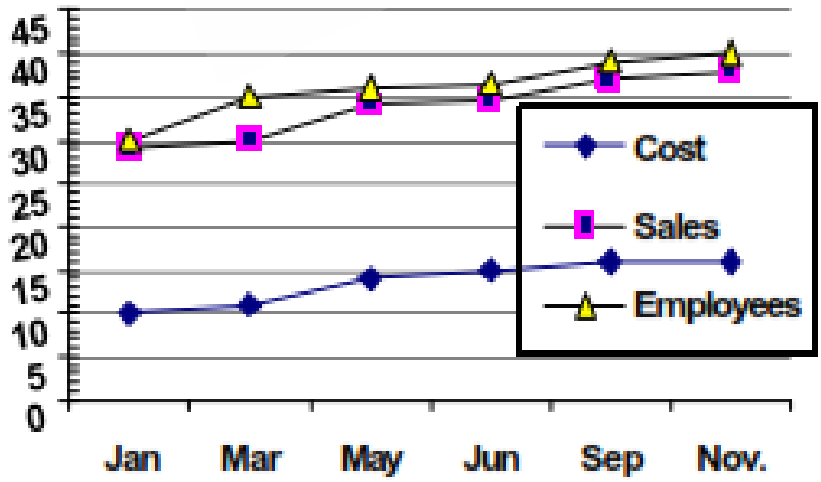

**DIRECTIONS for Questions 76 to 80: Refer to the following graph:**

**Q76. Which month has the highest profit per employee?**

1. September

2. July
3. January
4. March

**Q77. Which month records the highest profit?**

1. September
2. July
3. March
4. May

**Q78. In which month is the percentage increases in Sales over the Sales two months before, the highest?**

1. March
2. September
3. July
4. May

**Q79. In which month is the total increase in the Cost highest as compared to the Cost two months ago?**

1. March
2. September
3. July
4. May

**Q80. Assuming that no employee left the job, how many more people did the company take on in the given period?**

1. 4,600
2. 5,100
3. 5, 800
4. 6, 400

**DIRECTIONS for questions 81 to 84: Answer the questions on the basis of the information given below.**

**A team must be selected from ten probables - A, B, C, D, E, F, G, H, I and J. Of these, A, C, E and J are forwards, B, G and H are point guards and D, F and I are defenders.**

**Further the following conditions need to be observed:**

- **The team must have at least one forward, one point guard and one defender.**
- **If the team includes J, it must also include F.**

collegedunia.com

- **The team must include E or B, but not both.**
- **If the team includes G, it must also include F.**
- **The team must include exactly one among C, G and I.**
- **C and F cannot be members of the same team.**
- **D and H cannot be members of the same team.**
- **The team must include both A and D or neither of them.**

**There is no restriction on the number of members in the team.**

**Q81. What could be the size of the team that includes G?**

(1) 4

(2) 5

(3) 6

(4) More than one of the above

**Q82. What would be the size of the largest possible team?**

(1) 4

(2) 5

(3) 6

(4) 7

**Q83. Who cannot be included in a team of size 6?**

(1) A

(2) H

(3) J

(4) E

**Q84. What can be the size of the team that includes C?**

(1) 3

(2) 4

(3) 5

(4) More than one of the above

**DIRECTIONS for Questions 85 to 89: Use the following data:**

**Mulayam Software Co., before selling a package to its clients, follows the given schedule:**

collegedunia.com

| Month | Stage | Cost (Rs. '000 per man-month) |
|---|---|---|
| 1-2 | Specification | 40 |
| 3-4 | Design | 20 |
| 5-8 | Coding | 10 |
| 9-10 | Testing | 10 |
| 11-15 | Maintenance | 10 |

The number of people employed in each month is:

| Month | 1 | 2 | 3 | 4 | 5 | 6 | 7 | 8 | 9 | 10 | 11 | 12 | 13 | 14 | 15 |
|---|---|---|---|---|---|---|---|---|---|---|---|---|---|---|---|
| No. of people employed | 2 | 3 | 4 | 3 | 4 | 5 | 5 | 4 | 4 | 1 | 3 | 3 | 1 | 1 | 1 |

**Q85. Due to overrun in Design, the Design stage took three months, i.e. months 3, 4 and 5. The number of people working on Design in the fifth month was 5. Calculate the percentage change in the cost incurred in the fifth month. (due to improvement in "Coding" technique, the stage was completed in months 6- 8 only).**

1. 225%
2. 150%
3. 275%
4. 240%

**Q86. With reference to the above question, what is the cost incurred in the new "Coding" stage? (Under the new technique, 4 people work in the sixth month and 5 in the eighth).**

1. Rs. 1,40,000
2. Rs. 1,50,000
3. Rs. 1,60,000
4. Rs. 1,70,000

**Q87. Under the new technique, which stage of Software Development is most expensive for Mulayam Software company?**

1. Testing
2. Spolcification
3. Coding
4. Design

**Q88. Which five consecutive months have the lowest average cost per man-month under the new technique?**

1. 5

collegedunia

2. 9 - 13
3. 11 - 15
4. None of the these

**Q89. What is the difference in the cost between the old and the new techniques?**

1. Rs. 30,000
2. Rs. 60,000
3. Rs. 70,000
4. Rs. 40,000

**DIRECTIONS for questions 90 and 91: The question given below is followed by two statements, I and II. Study the information given in the two statements and assess whether the statements are sufficient to answer the question and choose the appropriate option from among the choices given below:**

**Q. 90 What percentage of the questions were attempted by Ramya in the exam?**

**I. 30% of the questions are attempted by both Ramya and Swathi.**
**II. The number of questions attempted by Ramya but not by Swathi is (5/8)th of the total number of questions attempted by Ramya.**

(1) The question can be answered by using one of the statements alone but not by the other.

(2) The question can be answered by using either statement alone.

(3) The question can be answered by using both the statements together, but cannot be answered by using either statement alone.

(4) The question cannot be answered even by using both the statements together.

**Q91. Each of Ankit and Bhanu belong to one of the tribes between truth tellers i.e., those who always speak the truth, and liars i.e., those who always lie. Do both of them belong to the same tribe?**

**I. Ankit : I am a liar, only if Bhanu is a truth teller.**
**II. Bhanu : I am a truth teller, only if Ankit is a liar.**

(1) The question can be answered by using one of the statements alone but not by the other.

(2) The question can be answered by using either statement alone.

(3) The question can be answered by using both the statements together, but cannot be answered by using either statement alone.

(4) The question cannot be answered even by using both the statements together.

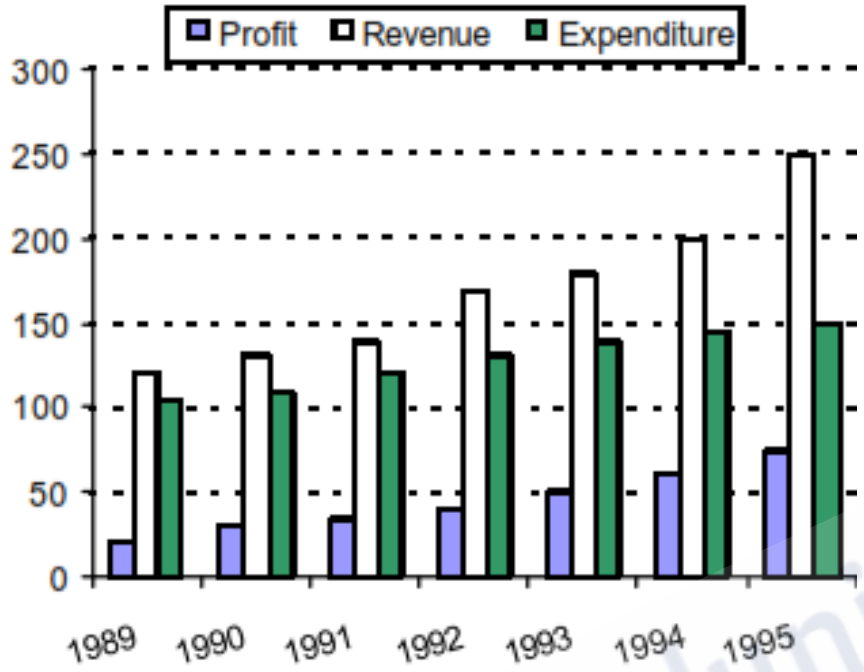

**DIRECTIONS for Questions 92 to 96: Answer the questions based on the following graph:**

**Q92. Which year of showed the greatest percentage increase in profit as compared to the previous year?**

1. 1993
2. 1994
3. 1990
4. 1992

**Q93. The average revenue collected in the given seven years is approximately:**

1. Rs. 164 lakh
2. Rs. 168 lakh
3. Rs. 171 lakh
4. Rs. 175 lakh

**Q94. In which year was the growth in expenditure greatest as compared to the previous year?**

1. 1993
2. 1995
3. 1991
4. 1992

**Q95. The expenditure for the seven years together form what percent of the revenues during the same period?**

1. 75%

2. 67%
3. 62%
4. 83%

**Q96. If the profit in 1996 shows the same annual rate of growth as it had shown in 1995 over the previous year, then what approximately will be the profit in 1996?**

1. Rs. 72 lakh
2. Rs. 86 lakh
3. Rs. 93 lakh
4. Rs. 78 lakh

**DIRECTIONS for Questions 97 to 100: Answer the questions based on the following table, which gives data about certain coffee producers in India:**

| | Production ('000 tones) | Capacity Utilisation (%) | Sales ('000 tonnes) | Total Sales Value (Rs. Cr.) |
|---|---|---|---|---|
| Brooke Bond | 2.97 | 76.50 | 2.55 | 31.15 |
| Nestle | 2.48 | 71.20 | 2.03 | 26.75 |
| Lipton | 1.64 | 64.80 | 1.26 | 15.25 |
| MAC | 1.54 | 59.35 | 1.47 | 17.45 |
| Total (incl. Others) | 11.60 | 61.30 | 10.67 | 132.80 |

**Q97. What is the maximum production capacity (in '000 tonnes) of Lipton for coffee?**

1. 2.53
2. 2.85
3. 2.24
4. 2.07

**Q98. The highest price of coffee per kg is for:**

1. Nestle
2. MAC
3. Lipton
4. Insufficient data

**Q99. What percent of the total market share (by Sales Value) is controlled by "Others"?**

1. 60%
2. 32%
3. 67%
4. Insufficient data.

**Q100. What approximately is the total production capacity (in tonnes) for coffee in India?**

1. 18, 100

2. 20, 300
3. 18,900
4. Insufficient data.

collegedunia.com